STANDARD SIX MID TERM TWO EXAM 2018
SCIENCE

1.

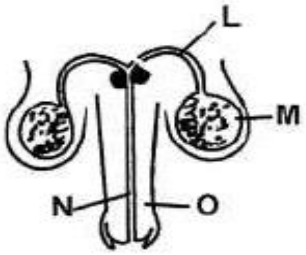

The diagram below shows parts of the male reproductive sex cells

Which letter represents the part that produces male reproductive sex cells?
A. O B. N
C. L D. M

2. Which one of the following is **not** a sign of malaria?
A. Chest pains
B. Feeling cold and shivering.
C. Vomiting and diarrhoea.
D. Pain in the joints

3. Digestion of food takes place in all the following parts **except**;
A. mouth B. liver
C. small intestine D. stomach

4. All the following animals are mammals **except**
A. sheep B. shark
C. lion D. whale

5.

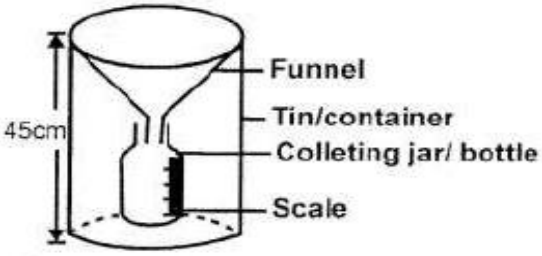

The diagram below shows a simple weather instrument.

Which statement is **false** about the above weather instrument?
A. It is used to measure the amount of rainfall.
B. The collecting jar should be narrow and clean.
C. It should be placed on top of the roof.
D. The scale should be labelled in millimetres.

6. Which group below consists of the pistil only?
A. Sepal, stigma and anther
B. Anther and filament.
C. Flower stalk and petal
D. Stigma, ovary and style

7. After how below long does ovulation take place in human beings?
A. 32 days
B. 28 months
C. 28 days
D. 56 days

8.

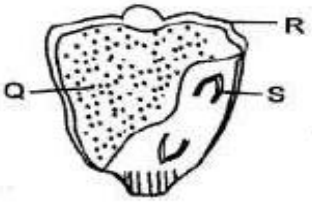

The diagram shows parts of a maize seed

Name the parts marked **Q, R** and **S** respectively.
A. Endosperm, seed coat, plumule.
B. Cotyledon, testa, plumule.
C. Testa, endosperm, radicle.
D. Endosperm, testa, radicle

9. Which one of the following is **not** an immunizable disease?
A. Measles B. Cholera
C. Malaria D. Yellow fever

10. Which pair of plants below have the same type of root?
A. Onions and carrot
B. Maize and peas.
C. Peas and beans.
D. Kales and rice

11. Medicines that are used to treat known diseases are called:
A. vaccines
B. supplementary medicines
C. pain relievers.
D. curative medicines

12. Which weather instrument below is **mainly** used to show the direction of wind?
A. Windvanes
B: Air thermometer
C. Raingauge
D. Liquid thermometer

13. Which one of the following is **not** a characteristic of a whale?
A. Body covered with fur.
B. Lays fertilised eggs.
C. Breathes through lungs.
D. Has a constant body temperature.

14.

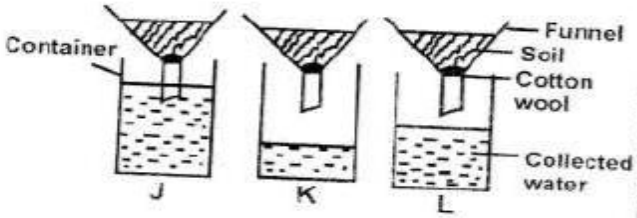

The set up drawn below was used to investigate a certain property of soil

Which letter represents the soil that is sand soil?
A. J
B. K.
C. J
D. None.

15. The following are conditions necessary for seed germination except
A. Soil
B. [illegible]
C. Warmth
D. Moisture

16. Which one of the following is **not** an effect of HIV/ AIDS infection on the nation?
A. Loss of well - trained people.
B. General feeling of shock.
C. High number of school dropouts
D. Congestion in hospital

17. Which part of the female reproductive system gives room for fertilisation?
A. Oviduct
B. Uterus
C. Vagina
D. Ovary

18. The following nutrients help in the formation of strong bones and teeth **except:**
A. Phosphorous
B. Calcium
C. Vitamin D
D. Iron

19.

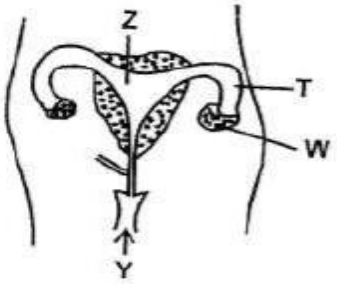

From the diagram below the name of the part marked **Z** is

A. ovary
B. womb
C. vagina
D. oviduct

20. Exchange of air in the breathing system takes place in the
A. air sacs
B. diaphragm
C. nose
D. trachea

21. Which one of the following is **not** a reason why we should go for HIV testing?
A. To know our status.
B. To overcome fear.
C. To spread the virus.
D. To campaign against HIV/AIDS

22. The following are all characteristics of wind pollinated flowers. Which one is **not**?
A. They produce many light pollen grain.
B. They are usually dull in colour.
C. They have hairy stigma
D. They are large in size.

23. Standard six pupils from a certain school were told to collect the following materials
(i) Wire
(ii) Strong polythene paper
(iii) Strong string
(iv) Strong pole
The weather instrument they were to construct is
A. Liquid thermometer. B. Windsock
C. Windvane D. raingauge

24. Which of the following animals is a reptile?
A. Chameleon B. Frog
C. Newt D. Salamander

25. Which one of the following is **not** a poor conductor heat?
A. Nail B. Wood
C. Glass D. Bone

26.

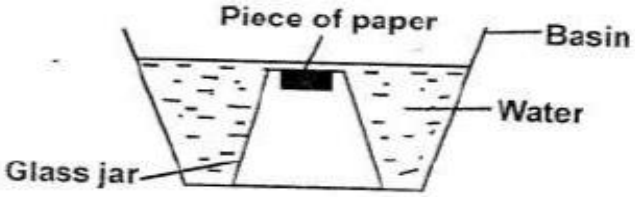

Standard five pupils from Nalondo primary school carried out the experiment shown below

From the above set up, the pupils concluded that,
A. liquids occupy space
B. air has definite mass
C. gases occupy space
D. liquids take the shape of the container.

27. Digestion of food ends in the
A. large intestine B. stomach
C. anus D. small intestine

28. Which one of the following is **not** a characteristic of clay soil?
A. It retains least amount of water.
B. It has the smallest particles.
C. It has the highest capillarity.
D. It is used in modelling

29. The loudness or softness of sound is called
A. noise B. volume
C. sound pollution D. pitch

30. Which material is **not** needed when comparing capillarity in soil?
A. Water
B. Biro pen casing
C. Pieces of cloth
D. Collecting jars.

31. Which one of the following is **not** a physical change in adolescent girls?
A. Widening of the shoulders.
B. Menstrual flow begins.
C. Hair grows under the armpit
D. They start producing mature sex cells

32. Pollen grains are produced on the
A. stigma B. anthers
C. ovary D. petals

33. Which one is a product obtained from a sheep?
A. Dairy B. Eggs
C. Mohair D. Mutton

34.

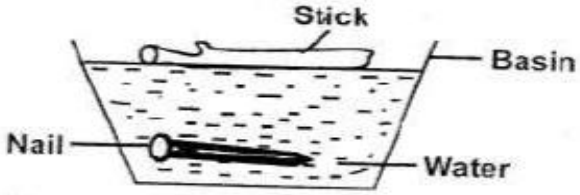

Moraa placed a very big stick and a nail on water as shown below

She concluded that
A. mass affect sinking and floating
B. size affects sinking and floating
C. type of material affect floating and sinking
D. shape does not affect floating and sinking

35.

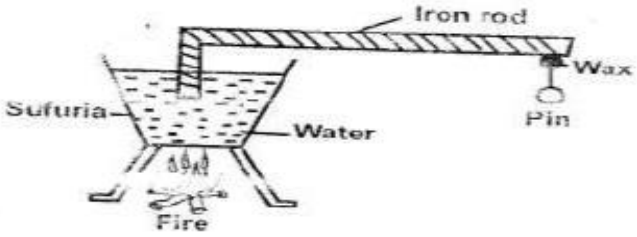

The experiment below was done by class five pupils

Heat reached the wax through which method of heat transfer?

36. Which one of the following is **not** a characteristic of liquids?
A. They expand when heated.
B. They have indefinite shape
C. they have definite mass
D. They condense when cooled

37. The quantity of matter in an object is called
A. solid B. mass
C. volume D. weight

38. Which one of the following is **not** a part of female reproductive systems?
A. Urethra B. Uterus
C. Oviduct D. Cervix

39. Which of the following types of teeth is the last to be shed?
A. Premolars B. Canines
C. Incisors D. Molars

40. Which soil has the best capillarity?
A. Sand
B. Loam
C. Clay
D. Both sand and loam

41. Which one is **not** an invertebrate?
A. Grasshopper B. Tick
C. Housefly D. Lizard

42. The **best** requirement for good health for a sick person is
A. rest
B. medical care
C. exercise
D. sleep

43. Which plant below cannot make its own food through photosynthesis?
A. Fern B. Sisal
C. Mould D. Moss

44. Which component of soil is made up of dead decayed matter?
A. Mineral particles.
B. Living organisms.
C. Water
D. Humus

45.

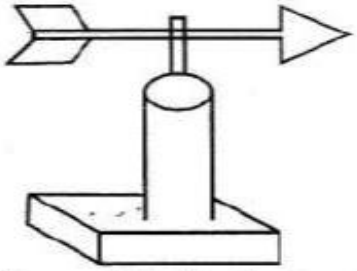

The arrow of the weather instrument drawn below was seen pointing South

From which direction was the wind blowing?
A. East B. West
C. South D. North

46. Which of the following can be controlled by draining stagnant water around our homes?
A. Malaria
B. Tuberculosis
C. Rickets
D. Marasmus

47. Which one of the following is **not** a fibre crop?
A. Sisal B. Sunflower
C. Palm tree D. Cotton

48. The following are all characteristics of nimbus clouds **except**
A. they are dark grey in colour.
B. they appear low in the sky.
C. their presence is a sign of heavy rain.
D. they look like bundles of cotton wool

49. Which pair of types of teeth are you **not** likely to use when eating groundnuts?
A. Molars and incisors
B. Canines and premolars
C. Incisors and canines
D. Premolars and molars

50. The following are proper ways of storing medicine **except**
A. using medicines for their recommended purpose.
B. keeping medicines away from direct sunlight.
C. storing medicines in lockable cupboards.
D. not storing medicines in soda bottles.